Year 1 Summer Themed

Maths Activity Booklet Answers

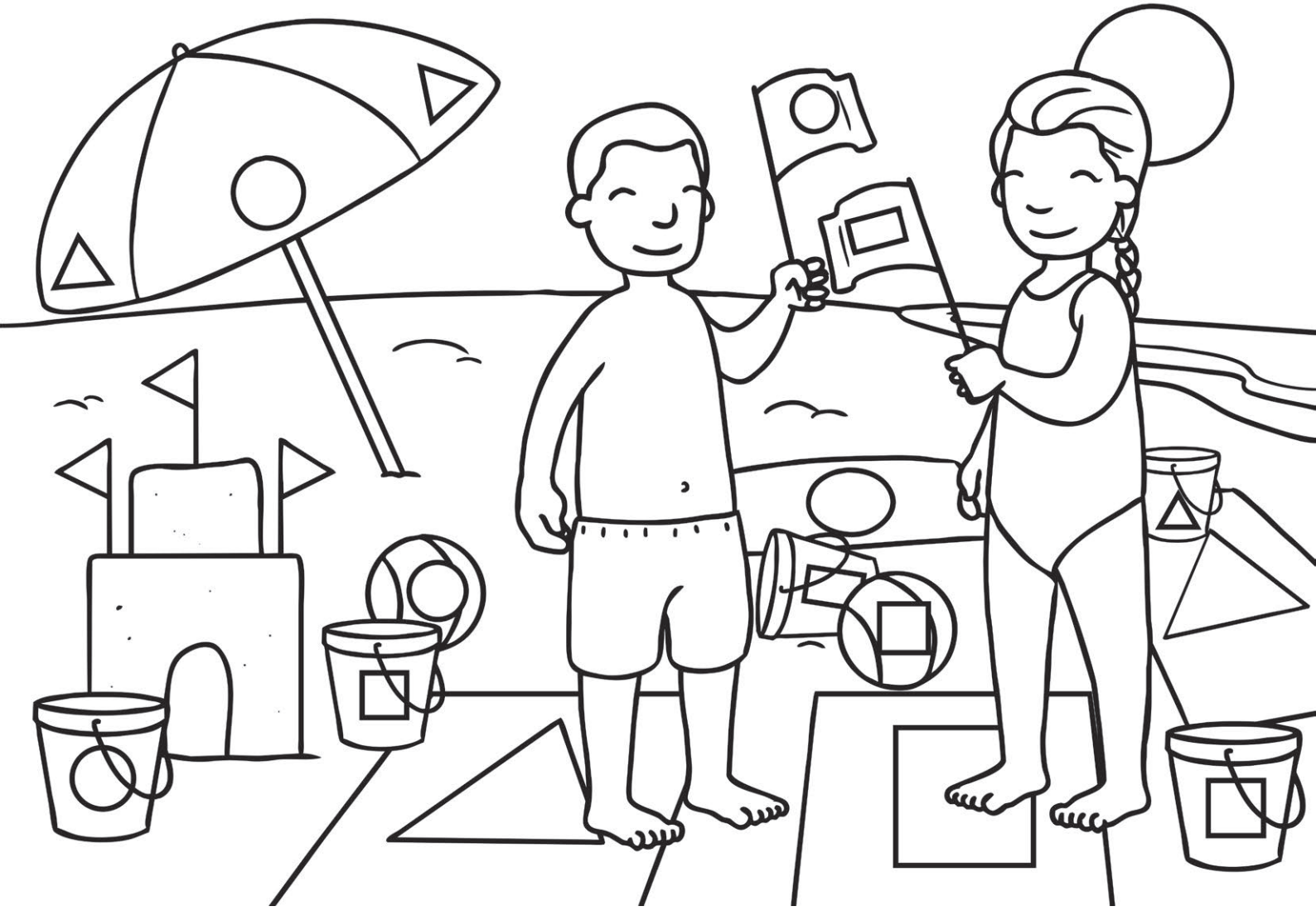

visit twinkl.com

Addition and Subtraction to 20 Colour by Number **Answers**

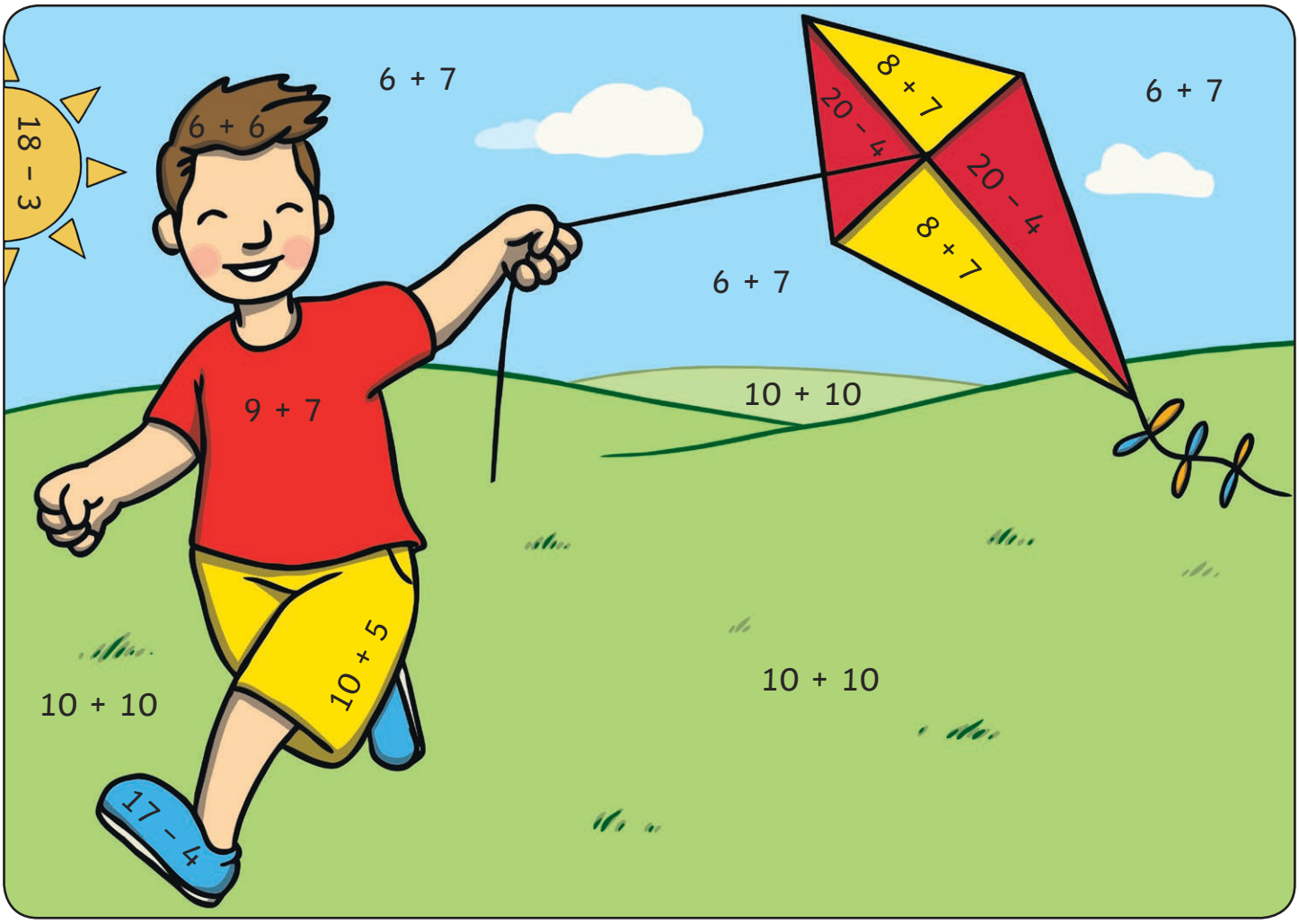

Answer:	**16**	**15**	**20**	**12**	**13**
Colour:	red	yellow	green	brown	blue

visit twinkl.com

Addition and Subtraction to 20 Summer Mosaic **Answers**

yellow = 0-8 pink = 9-15 brown = 16-20

						17 – 1	
			19 – 4	9 + 6		17 + 2	
		10 – 1	6 + 5	19 – 10	12 + 2	18 – 2	
	15 – 4	12 + 3	18 – 9	11 + 2	17 – 2	5 + 8	
	20 – 20	5 + 2	17 – 9	2 + 6	2 – 1	2 + 2	
	9 – 1	8 + 0	10 – 2	1 + 6	18 – 10	4 + 3	
		14 – 7	6 – 3	3 + 2	5 + 2		
			7 – 4	20 – 12			
			5 + 1	2 + 6			

Challenge: You have 5 ice creams. You eat 2. How many do you have left? Write this problem as a calculation.

5 – 2 = 3

visit twinkl.com

I Spy and Count to 20 **Answers**

Object	Numeral	Number Word	Object	Numeral	Number Word
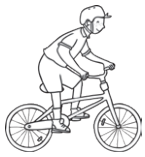	**10**	**ten**	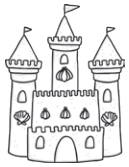	**4**	**four**
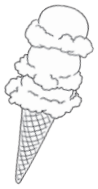	**2**	**two**	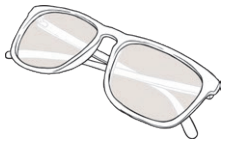	**9**	**nine**
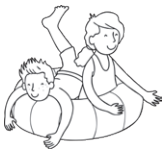	**3**	**three**	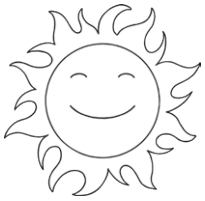	**11**	**eleven**
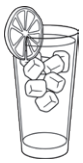	**12**	**twelve**	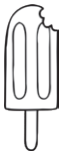	**15**	**fifteen**

2D Shape Hunt **Answers**

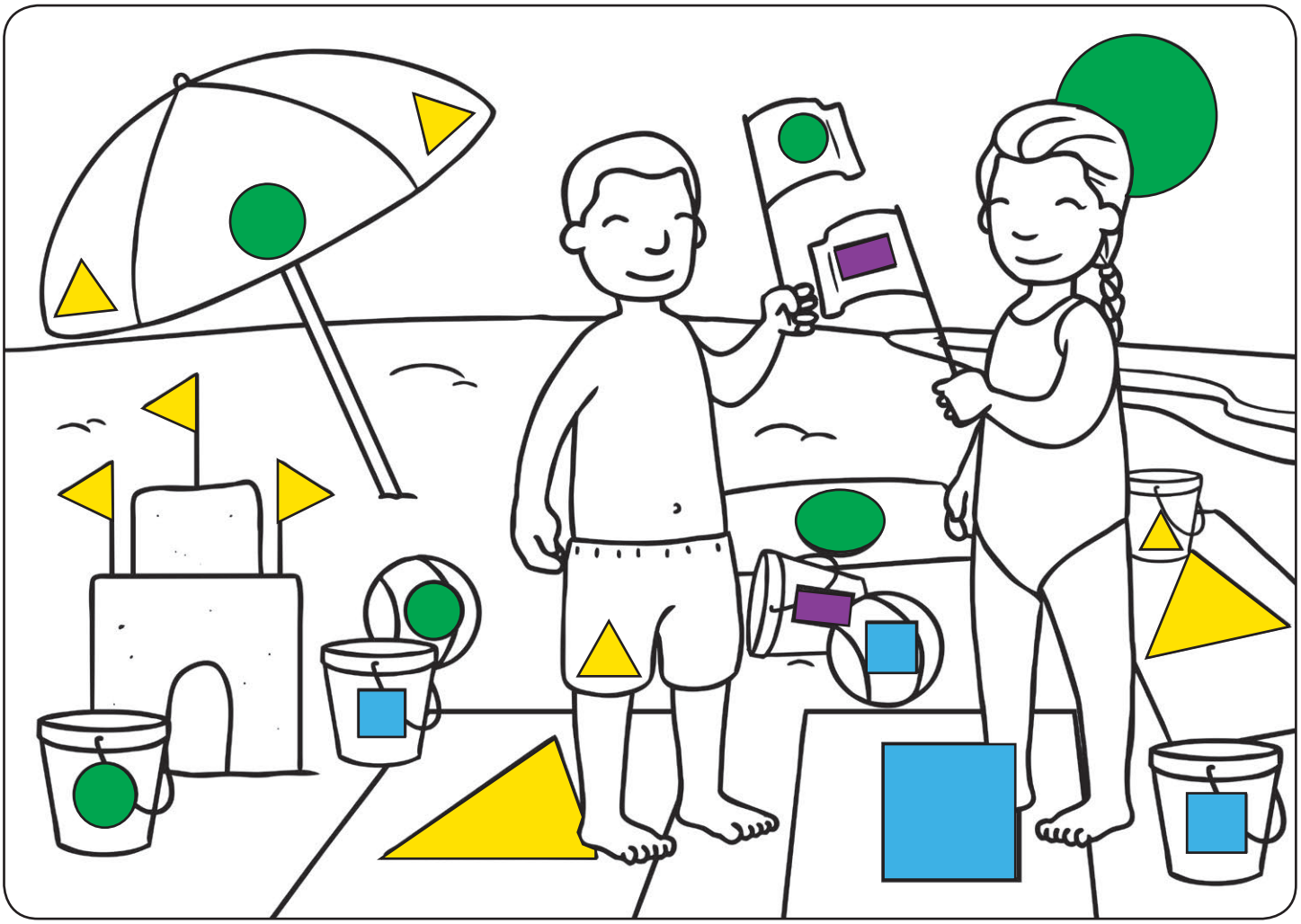

●	6	■	4
▲	9	▬	2

visit twinkl.com

Number Representations to 20 Match Up **Answers**

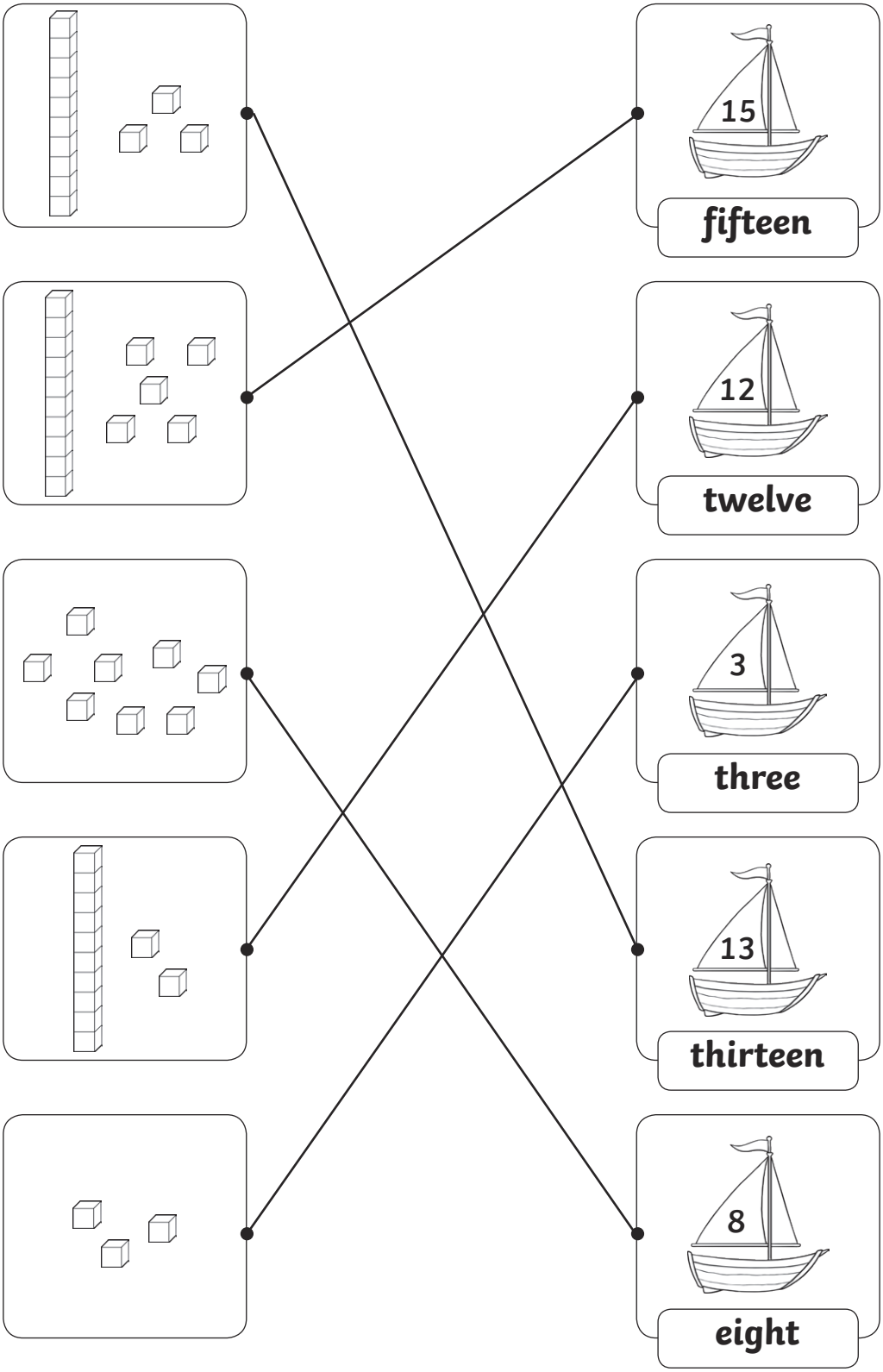

visit twinkl.com

Summer Fruits Fractions **Answers**

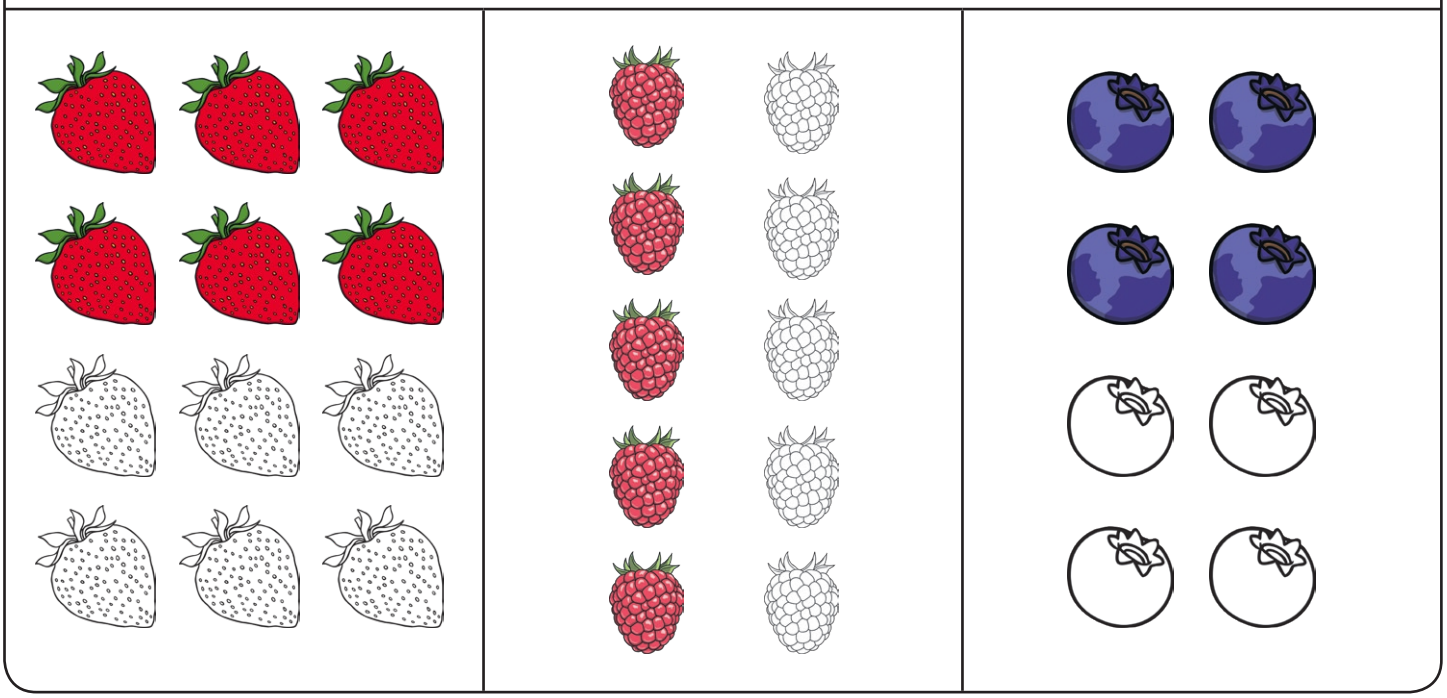

For each group of summer fruits, colour in $\frac{1}{2}$.

Other combinations may be coloured, provided it is the correct amount of fruit.

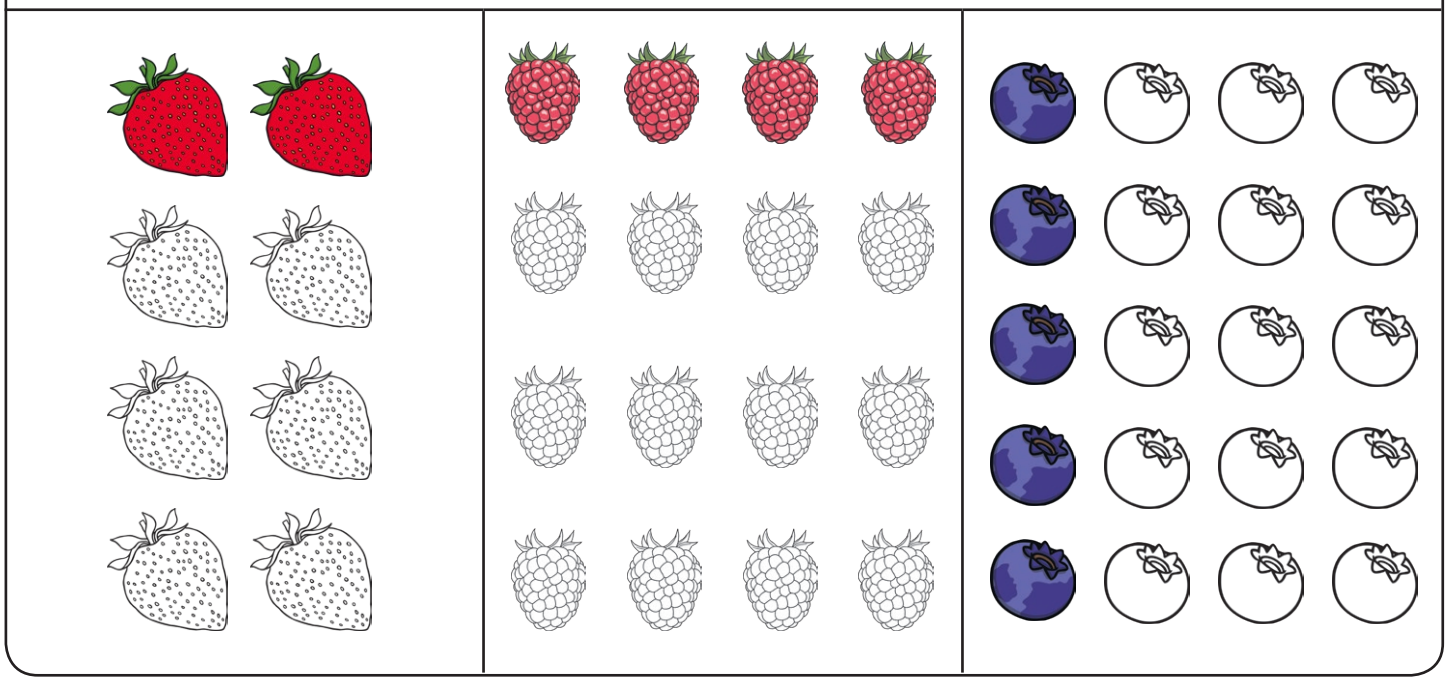

For each group of summer fruits, colour in $\frac{1}{4}$.

Other combinations may be coloured, provided it is the correct amount of fruit.

visit twinkl.com

Telling the Time **Answers**

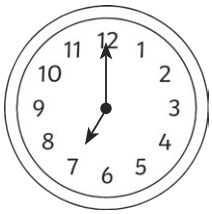
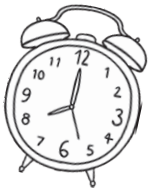

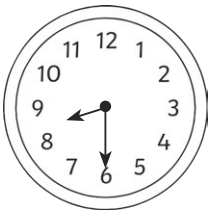

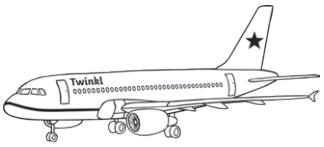

What time do you get up to go on holiday?
7 o'clock

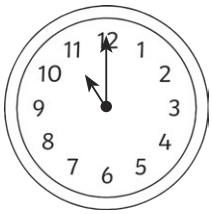

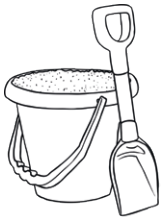

What time do you set off on holiday?
half past 8

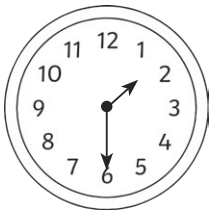

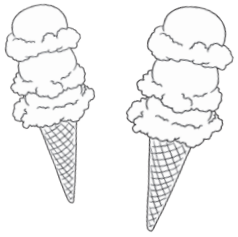

What time do you play on the beach?
11 o'clock

What time do you eat an ice cream?
half past 1

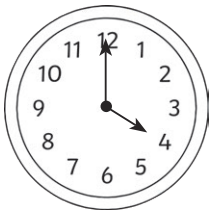
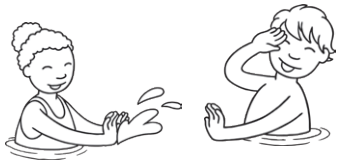

At 4 o'clock, you go swimming. Draw the hands on the clock.

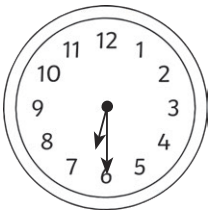
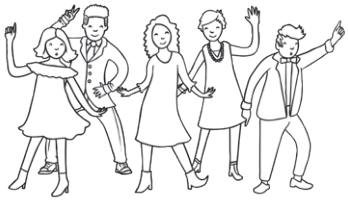

At half past 6, you go to a disco. Draw the hands on the clock.

If you go on holiday the day after Sunday, what day will you go on holiday?
Monday

If you go to the beach on the second day of your holiday, what day will you go to the beach?
Tuesday

visit twinkl.com

Counting in 2s Maze **Answers**

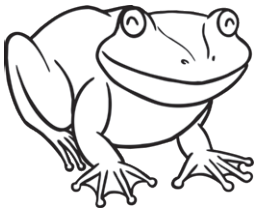

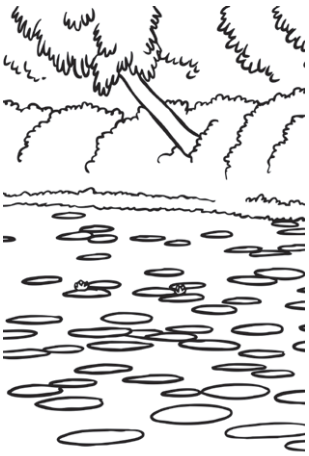

		0	**2**	**4**	**6**	**8**	2	8
		10		8		**10**		12
		2	14	**16**	**14**	**12**	46	4
		12		**18**		16		34
10	8	4	44	**20**	**22**	**24**	32	6
2		22		30		**26**		36
6	4	**36**	**34**	**32**	**30**	**28**	14	2
20		**38**		28		8		
2	26	**40**	32	30	28	2		
24		**42**		46		**54**		
2	6	**44**	**46**	**48**	**50**	**52**		

visit twinkl.com

Picnic Time Multiplication **Answers**

1.

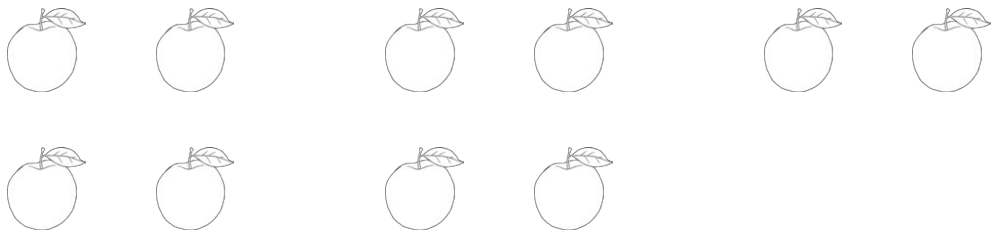

5 children are on a picnic. Each child eats 2 apples. How many apples are eaten?

Answer:	**10**

2.

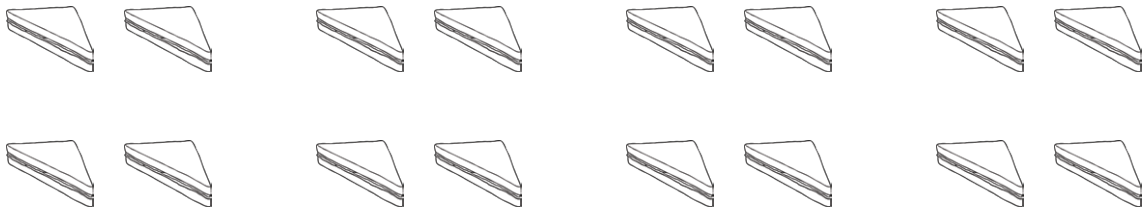

8 children are on a picnic. Each child eats 2 sandwiches. How many sandwiches are eaten?

Answer:	**16**

3.

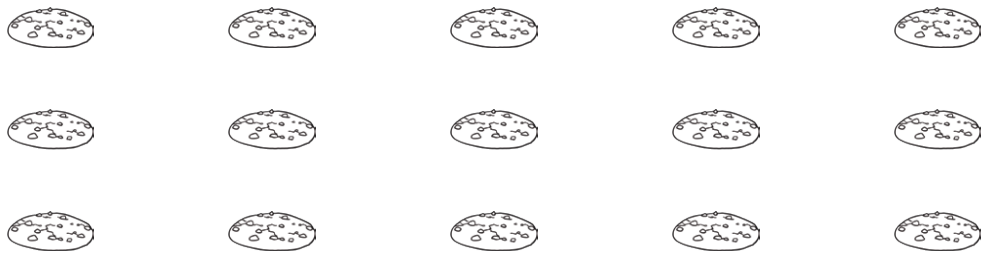

3 children are on a picnic. Each child eats 5 biscuits. How many biscuits are eaten?

Answer:	**15**

visit twinkl.com